Name: _____

provided by: www.TheTeachersCorner.net

What Time Is It?

Write the time shown below each clock.

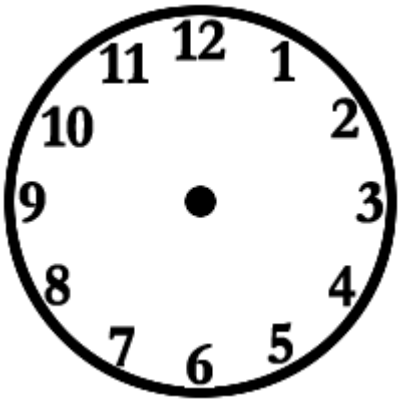

1. 9:00 _____

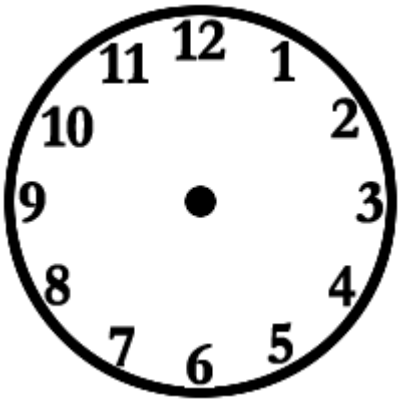

2. 2:00 _____

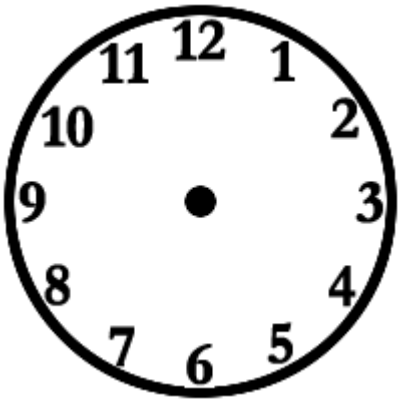

3. 12:00 _____

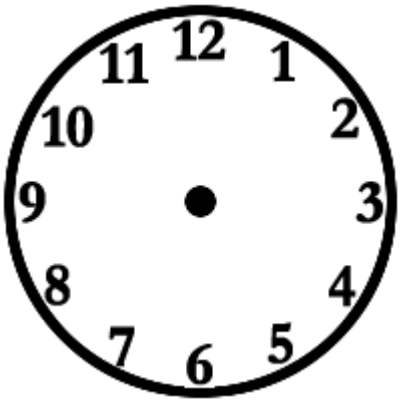

4. 7:00 _____

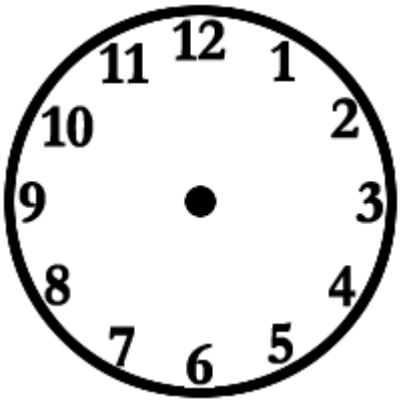

5. 8:00 _____

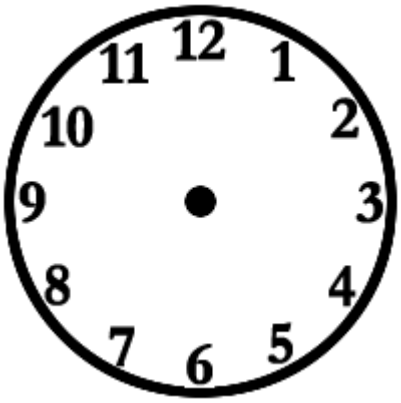

6. 10:00 _____

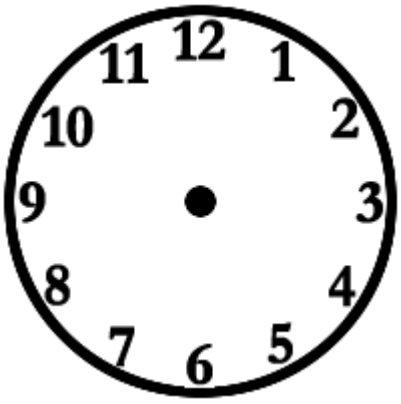

7. 6:00 _____

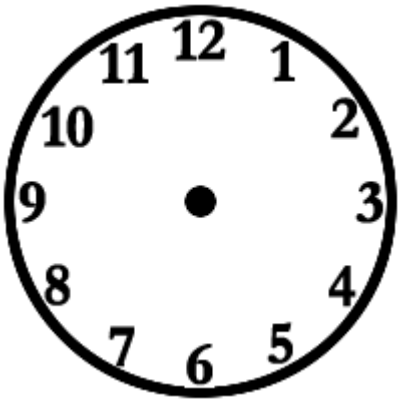

8. 5:00 _____

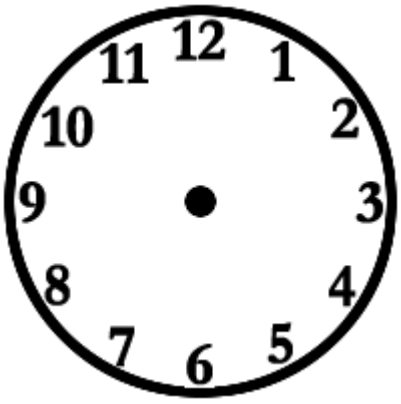

9. 1:00 _____

Name: _____

provided by: www.TheTeachersCorner.net

What Time Is It?

Write the time shown below each clock.

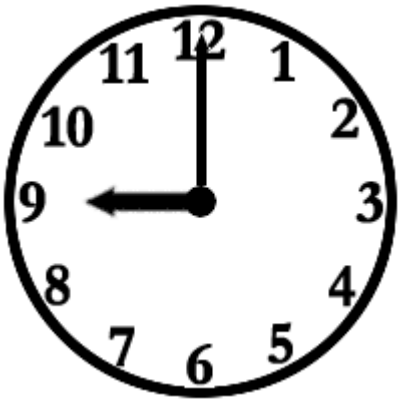

1. 9:00 _____

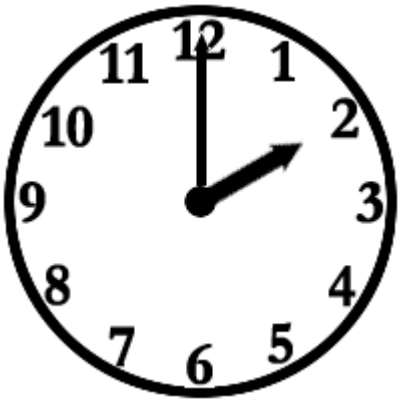

2. 2:00 _____

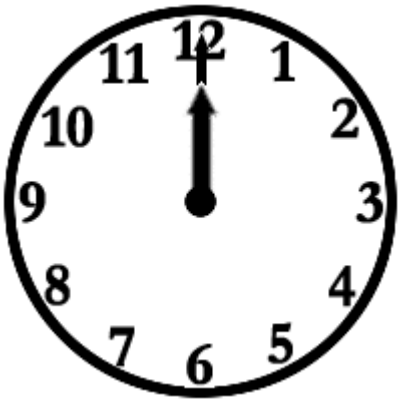

3. 12:00 _____

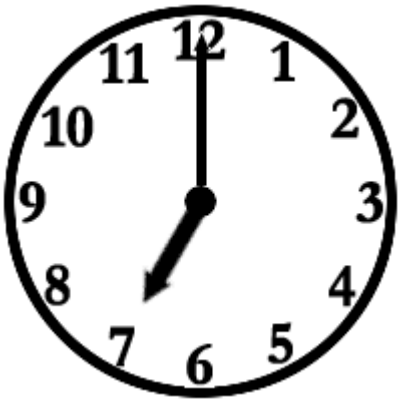

4. 7:00 _____

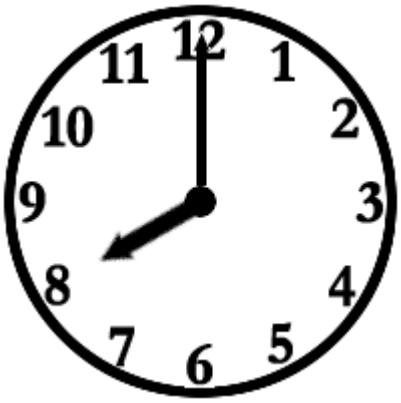

5. 8:00 _____

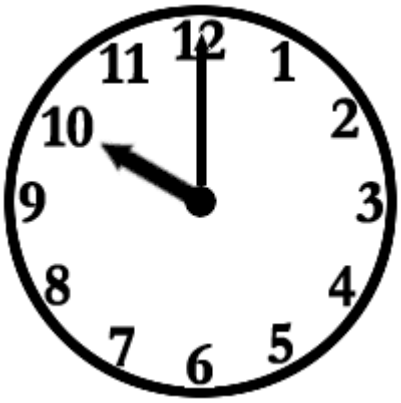

6. 10:00 _____

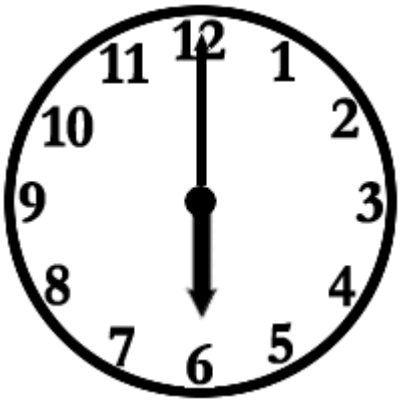

7. 6:00 _____

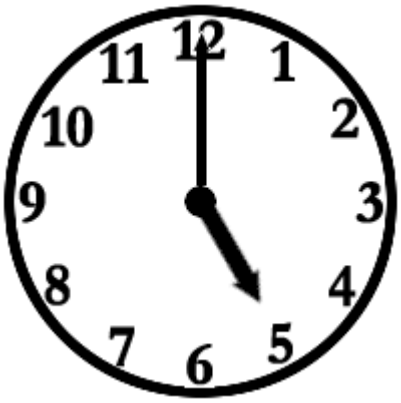

8. 5:00 _____

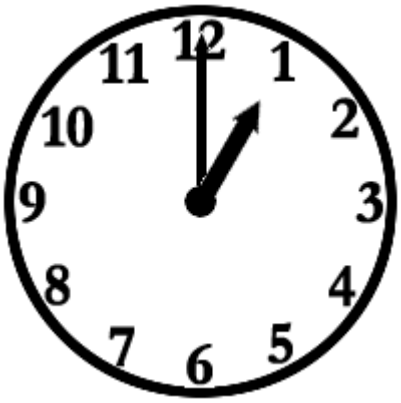

9. 1:00 _____